Вычисление числа степеней свободы механической системы

Определить число степеней свободы системы по формуле W =3Д-2Ш-С.

Вариант 1

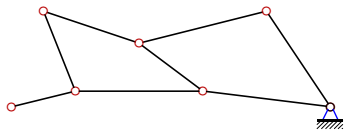

*Д*22.

Вариант 2

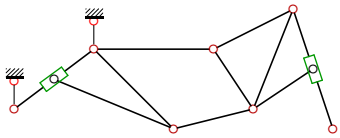

*Д*22.

Вариант 3

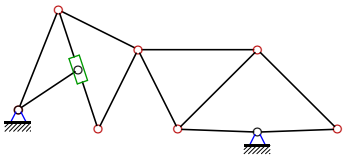

*Д*22.

Вариант 4

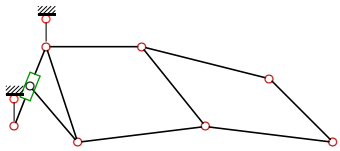

*Д*22.

Вариант 5

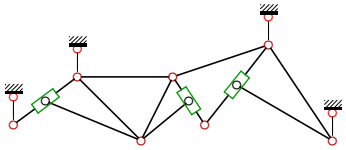

*Д*22.

Вариант 6

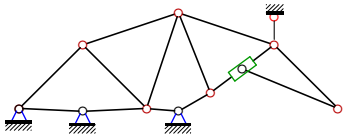

*Д*22.

Вариант 7

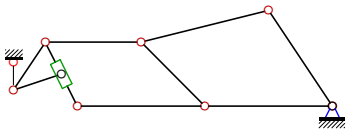

*Д*22.

Вариант 8

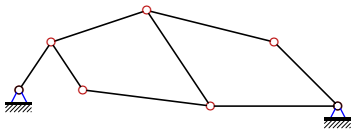

*Д*22.

Вариант 9

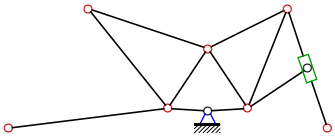

*Д*22.

Вариант 10

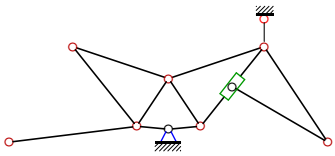

*Д*22.

Вариант 11

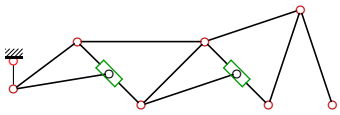

*Д*22.

Вариант 12

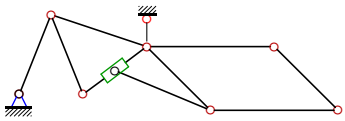

*Д*22.

Вариант 13

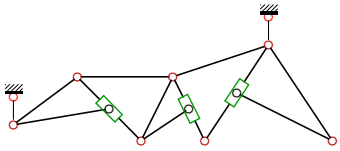

*Д*22.

Вариант 14

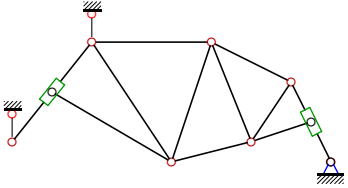

*Д*22.

Вариант 15

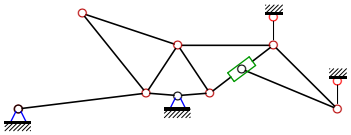

*Д*22.

Вариант 16

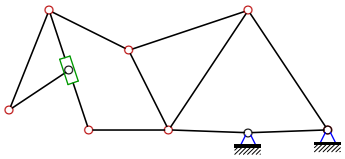

*Д*22.

Вариант 17

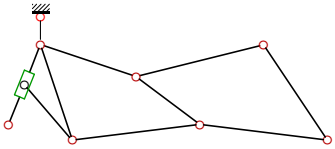

*Д*22.

Вариант 18

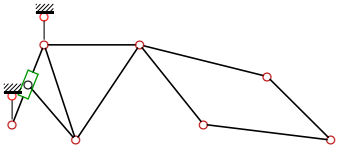

*Д*22.

Вариант 19

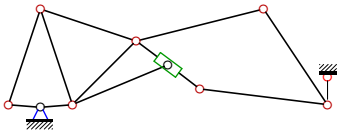

*Д*22.

Вариант 20

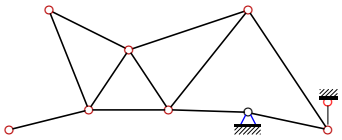

*Д*22.

Вариант 21

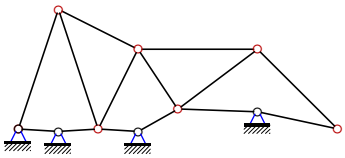

*Д*22.

Вариант 22

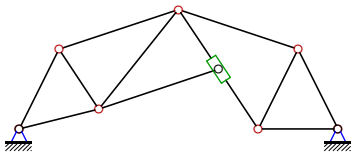

*Д*22.

Вариант 23

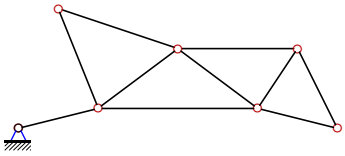

*Д*22.

Вариант 24

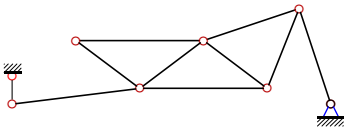

*Д*22.

Вариант 25

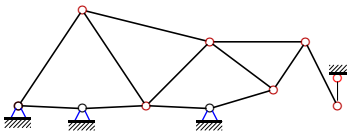

*Д*22.

Вариант 26

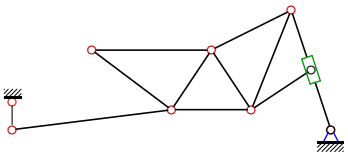

*Д*22.

Вариант 27

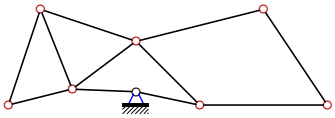

*Д*22.

Вариант 28

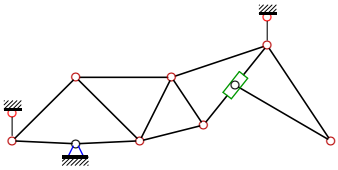

*Д*22.

Вариант 29

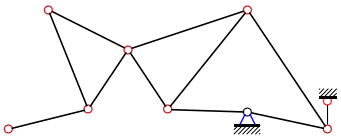

*Д*22.

Вариант 30

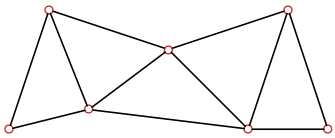

*Д*22.

Ответы

1	4
2	4
3	2
4	4
5	2
6	-1
7	3
8	2
9	4
10	3
11	5
12	3
13	4
14	1
15	0
16	2
17	5
18	4
19	3
20	2
21	-2
22	0
23	2
24	2
25	-1
26	2
27	3
28	1
29	3
30	3